Name : ---------- Date : ----------

Balancing Chemical Equations

Balance the following chemical equations.

1. $CuO + H_2 \rightarrow Cu + H_2O$

2. _____ Al + _____ $H_2SO_4 \rightarrow$ + _____ H_2

3. $MgBr_2 + Cl_2 \rightarrow MgCl_2 + Br_2$

4. SnO_2 + _____ $C \rightarrow Sn$ + _____ CO

5. $Pb(NO_3)_2 + H_2S \rightarrow PbS$ + _____ HNO_3

6. _____ $HgO \rightarrow$ _____ $Hg + O_2$

7. _____ $KClO_3 \rightarrow$ _____ KCl + _____ O_2

8. N_2 + _____ $H_2 \rightarrow$ _____ NH_3

9. _____ $NaBr + Cl_2 \rightarrow$ _____ $NaCl + Br_2$

10. Zn + _____ $AgNO_3 \rightarrow Zn(NO_3)_2$ + _____ Ag

11. Sn + _____ $Cl_2 \rightarrow SnCl_4$

12. $Ba(OH)_2 \rightarrow BaO + H_2O$

13. $Mg(OH)_2$ + _____ $HCl \rightarrow MgCl_2$ + _____ H_2O

14. Na_2CO_3 + _____ $HCl \rightarrow$ _____ $NaCl + H_2CO_3$

15. $NH_4NO_2 \rightarrow N_2$ + _____ H_2O

Name : _____ Date : _____

Balancing Chemical Equations

Answers

1. $CuO + H_2 \rightarrow Cu + H_2O$

2. __2__ Al + __3__ $H_2SO_4 \rightarrow$ + __3__ H_2

3. $MgBr_2 + Cl_2 \rightarrow MgCl_2 + Br_2$

4. SnO_2 + __2__ $C \rightarrow Sn$ + __2__ CO

5. $Pb(NO_3)_2 + H_2S \rightarrow PbS$ + __2__ HNO_3

6. __2__ $HgO \rightarrow$ __2__ $Hg + O_2$

7. __2__ $KClO_3 \rightarrow$ __2__ KCl + __3__ O_2

8. N_2 + __3__ $H_2 \rightarrow$ __2__ NH_3

9. __2__ $NaBr + Cl_2 \rightarrow$ __2__ $NaCl + Br_2$

10. Zn + __2__ $AgNO_3 \rightarrow Zn(NO_3)_2$ + __2__ Ag

11. Sn + __2__ $Cl_2 \rightarrow SnCl_4$

12. $Ba(OH)_2 \rightarrow BaO + H_2O$

13. $Mg(OH)_2$ + __2__ $HCl \rightarrow MgCl_2$ + __2__ H_2O

14. Na_2CO_3 + __2__ $HCl \rightarrow$ __2__ $NaCl + H_2CO_3$

15. $NH_4NO_2 \rightarrow N_2$ + __2__ H_2O